Spring

# Maths Activity Booklet

Name: _____

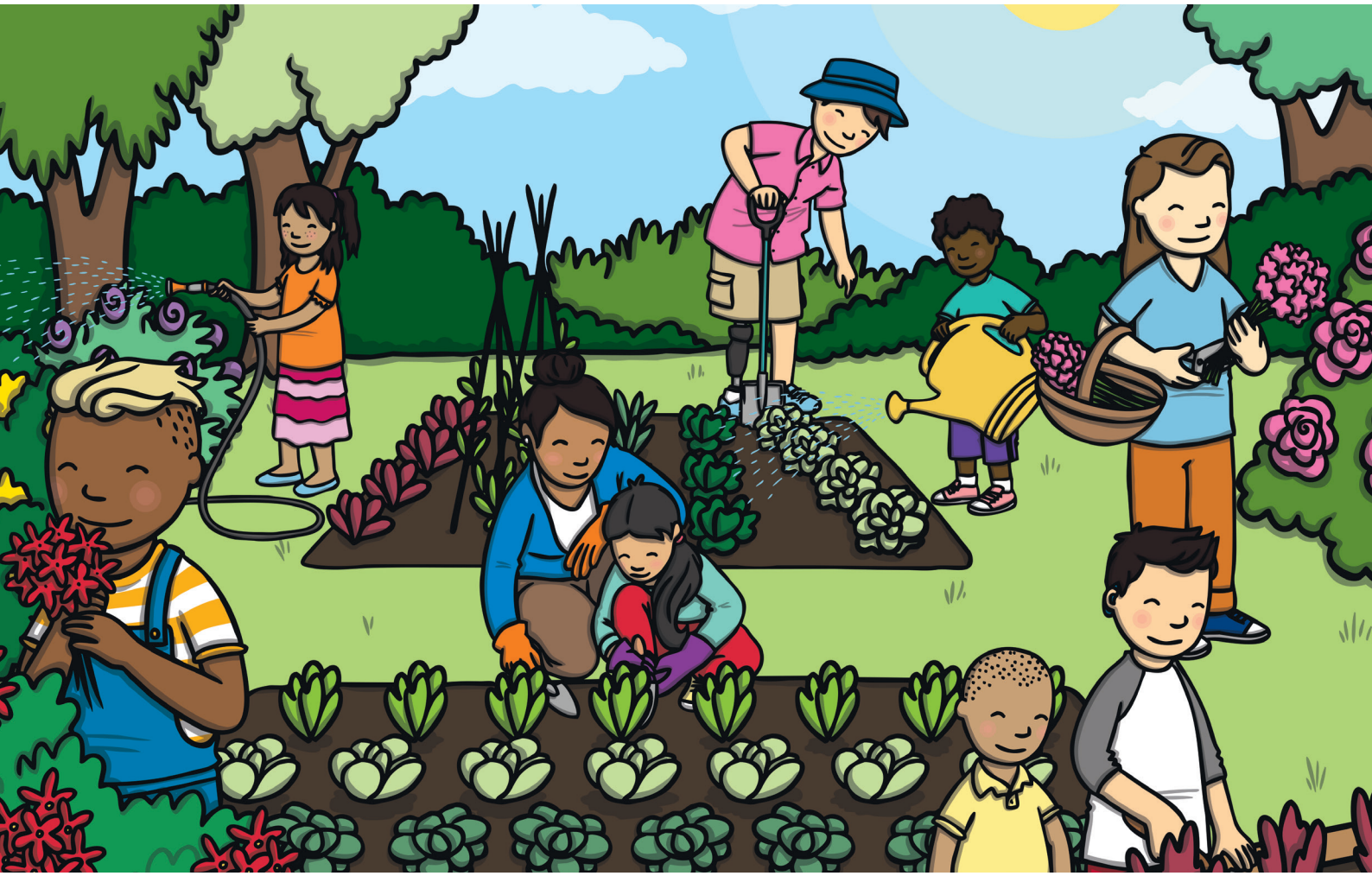

twinkl visit twinkl.com

# Springtime Colour by Multiplication

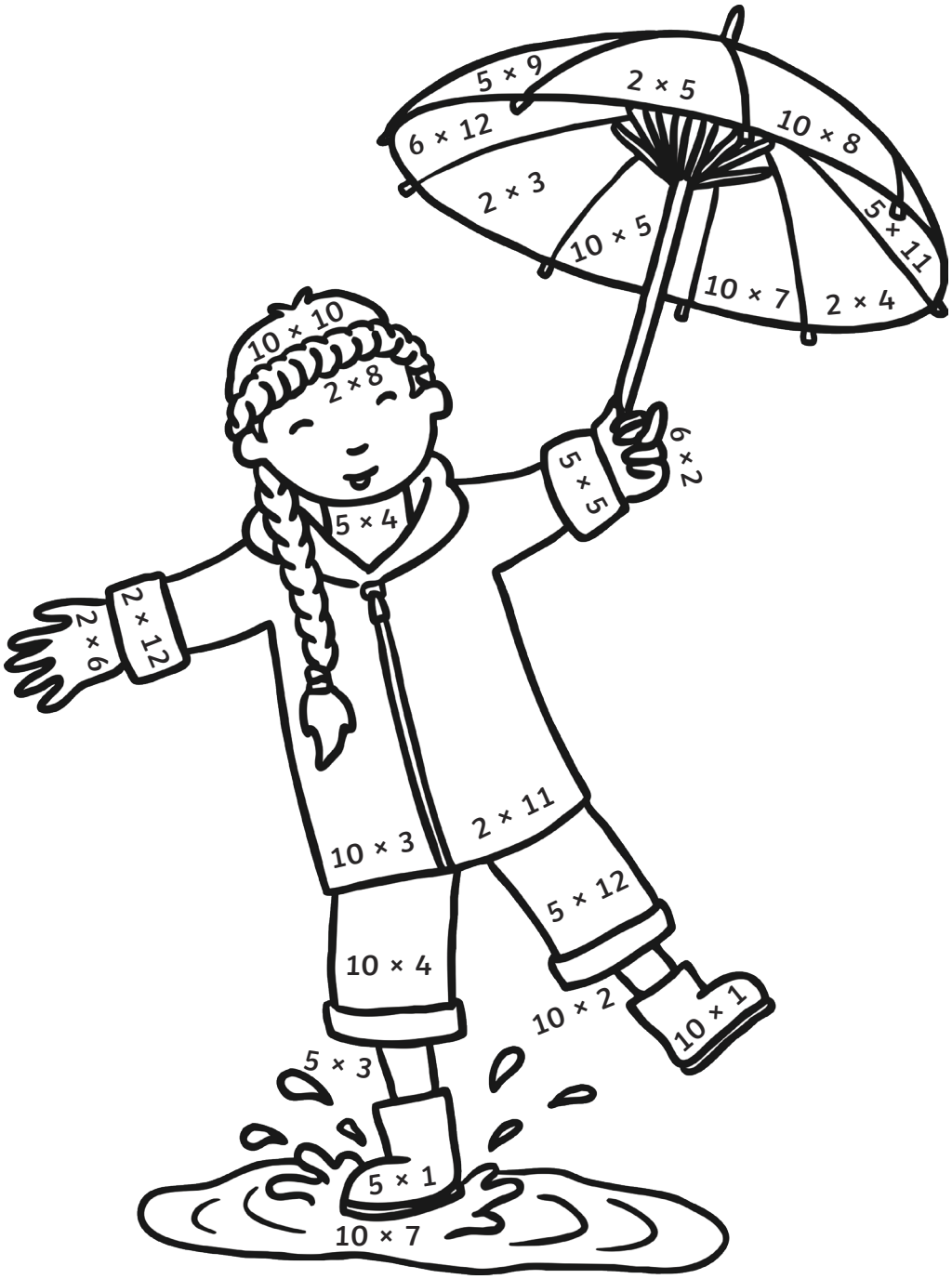


| Answer: | 1-10 | 11-20 | 21-30 | 31-60 | 61-80 | 81-100 |
|---|---|---|---|---|---|---|
| **Colour:** | Red | Skin colour of your choice | Yellow | Green | Blue | Brown |



visit twinkl.com

# 2D Shape Picture

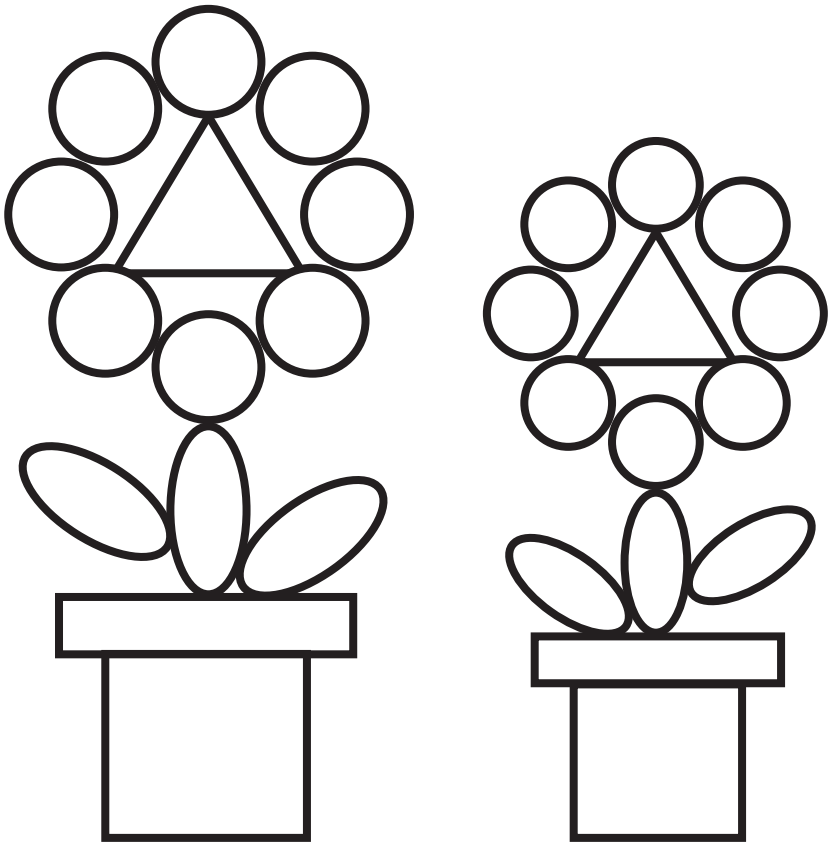

Write the shape properties and colour the 2D shapes hidden in this spring picture.

| Shape | Name | Number of Sides | Number of Vertices | Colour |
|---|---|---|---|---|
| ○ | | | | Pink |
| △ | | | | Yellow |
| ▭ | | | | Brown |
| ⬭ | | | | Green |



visit twinkl.com

# Spring Mosaic

Solve the calculations to reveal the hidden picture.
Each answer has a special colour.

| **Answer:** | **1-12** | **14-35** | **40-55** | **60-80** |
|---|---|---|---|---|
| **Colour:** | Green | Yellow | Orange | Brown |

| | | | | | | | | |
|---|---|---|---|---|---|---|---|---|
| | | | | 37 + 15 | | | | |
| | | 22 + 10 | 20 + 20 | 39 + 11 | 50 – 10 | 35 – 12 | | |
| | 15 + 14 | 11 + 12 | 80 – 30 | 44 + 6 | 55 – 12 | 18 + 12 | 19 + 8 | |
| | | 35 – 9 | 34 – 10 | 30 – 5 | 29 + 3 | 13 + 10 | | |
| | | | | 10 + 10 | | | | |
| | 3 + 8 | | | 6 + 6 | | | 7 + 3 | |
| | | 15 – 4 | | 10 – 8 | | 3 + 3 | | |
| | | | 5 + 5 | 5 + 3 | 19 – 10 | | | |
| 30 + 30 | 90 – 20 | 55 + 25 | 70 – 9 | 11 – 1 | 55 + 11 | 56 + 15 | 35 + 35 | 80 – 12 |



visit twinkl.com

# Comparing Numbers to 100

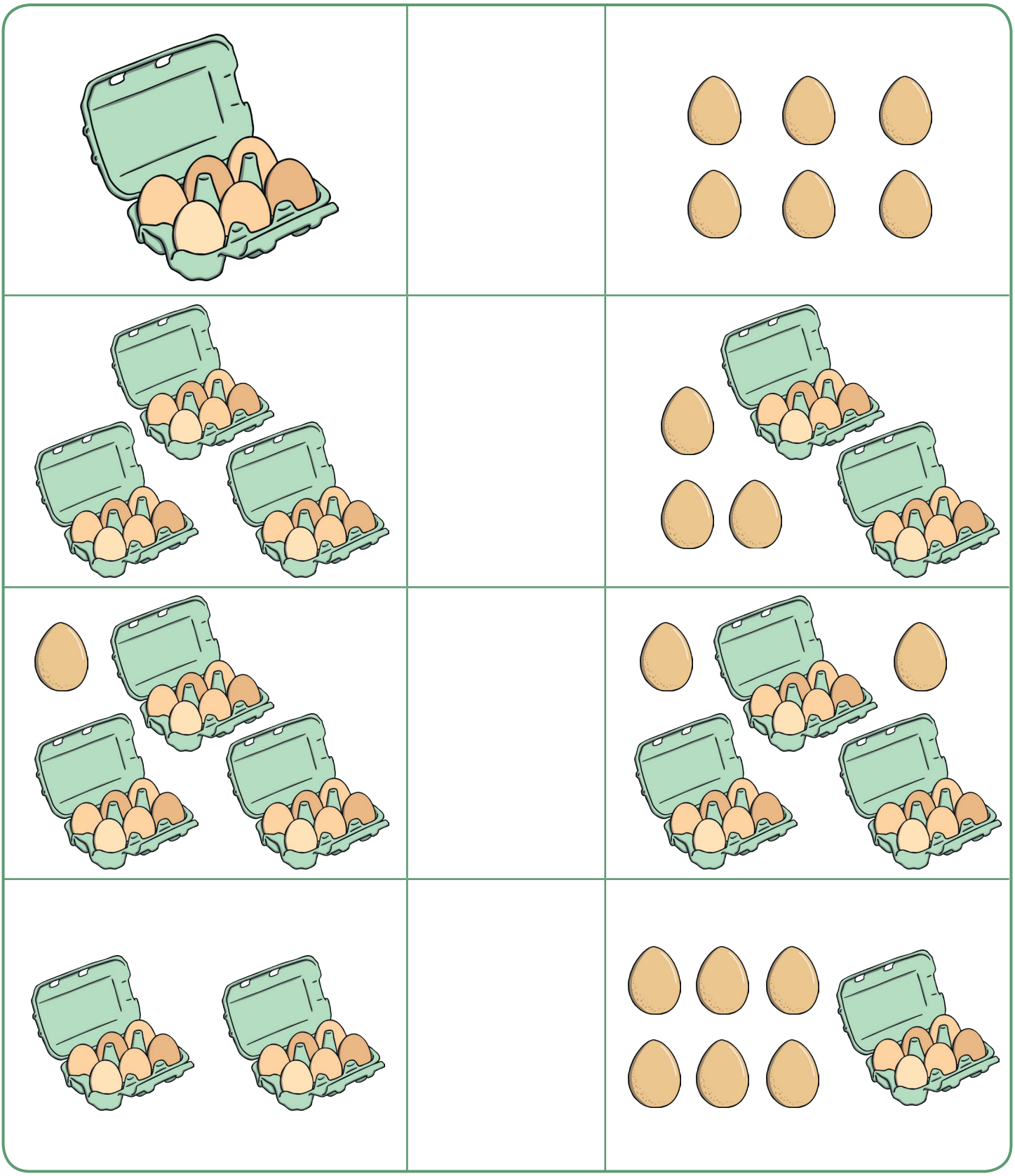

Use the >, < or = symbol to compare the number of eggs.

visit twinkl.com

# Count in 3s Dot to Dot

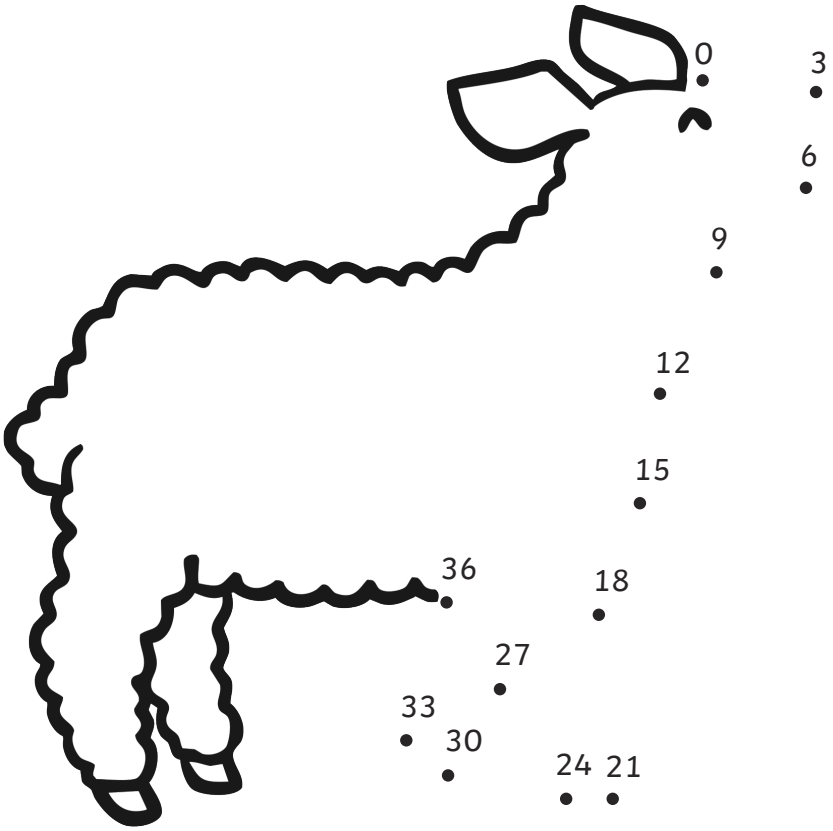

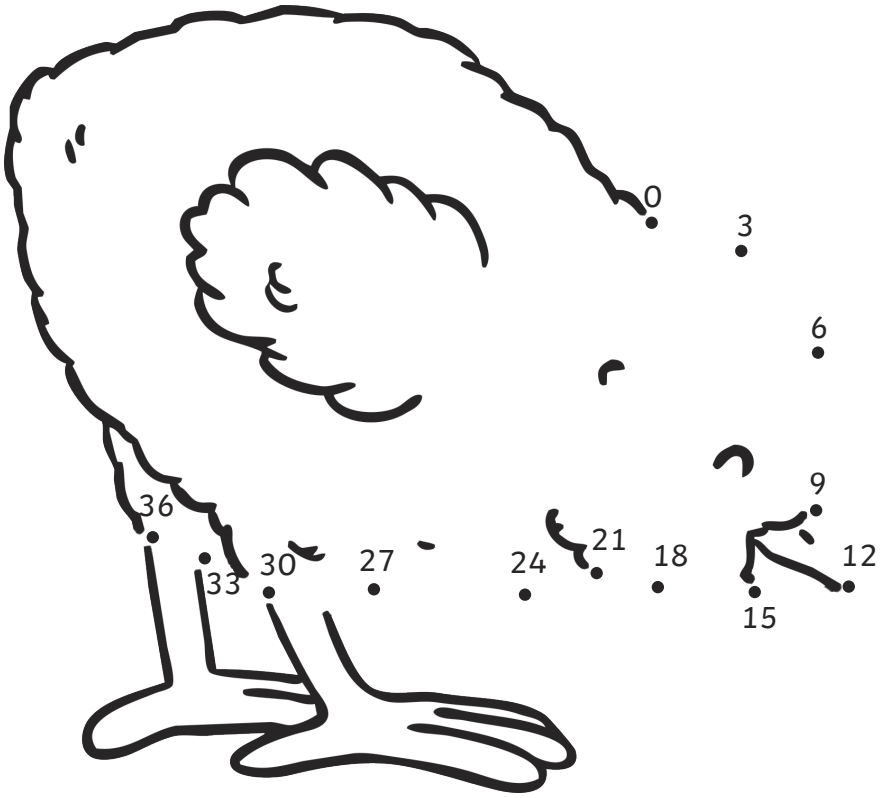

Join the dots to reveal the two spring pictures!

visit twinkl.com

# Spring Lines of Symmetry

Complete the other halves of these spring pictures.

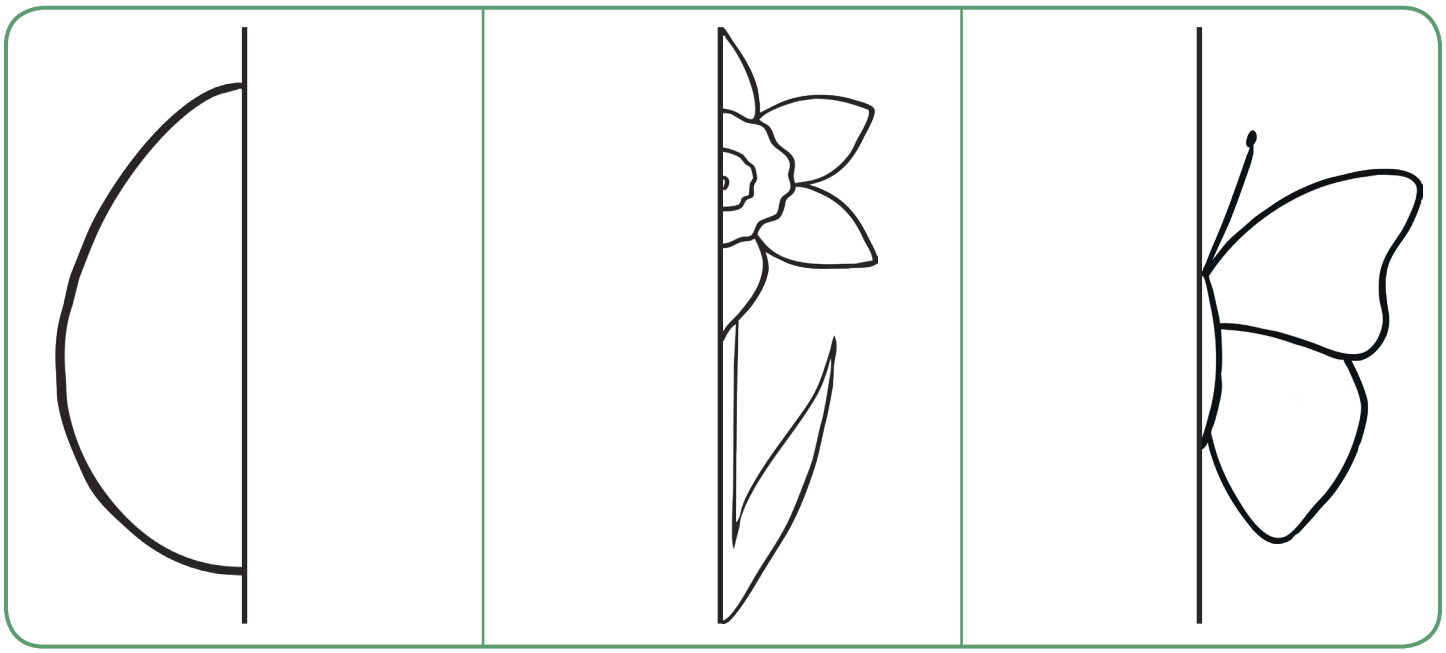

Are these lines of symmetry correct? Tick or cross.

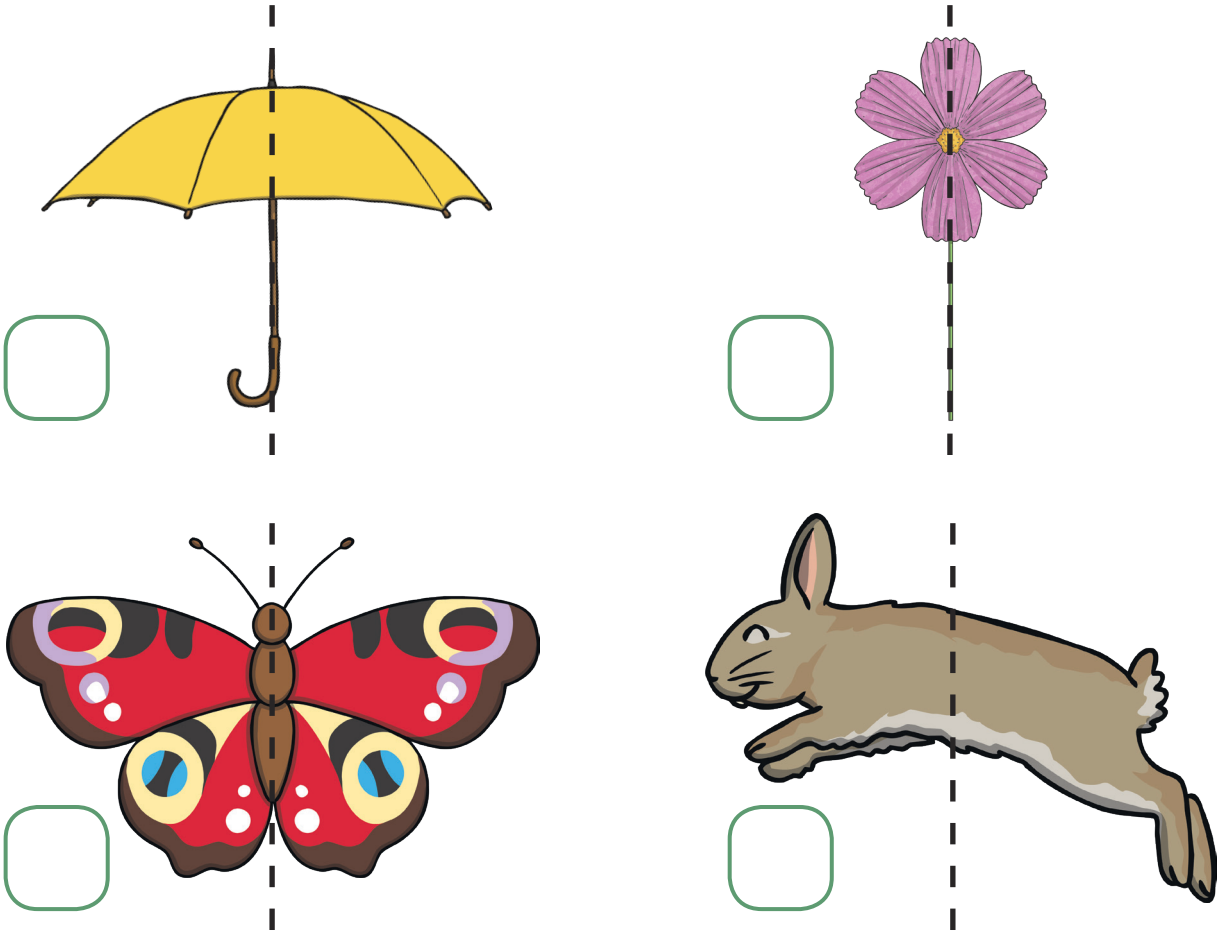



visit twinkl.com

# Spring Fractions

Colour the correct fractions of the spring pictures.

**For each group of spring pictures, colour in $\frac{1}{2}$.**

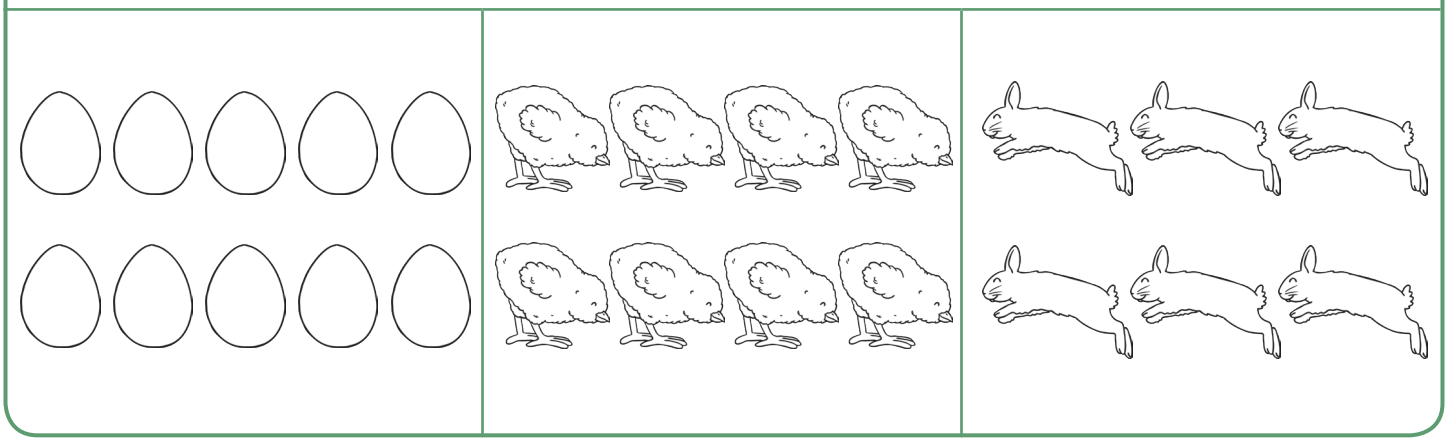

**For each group of spring pictures, colour in $\frac{1}{4}$.**

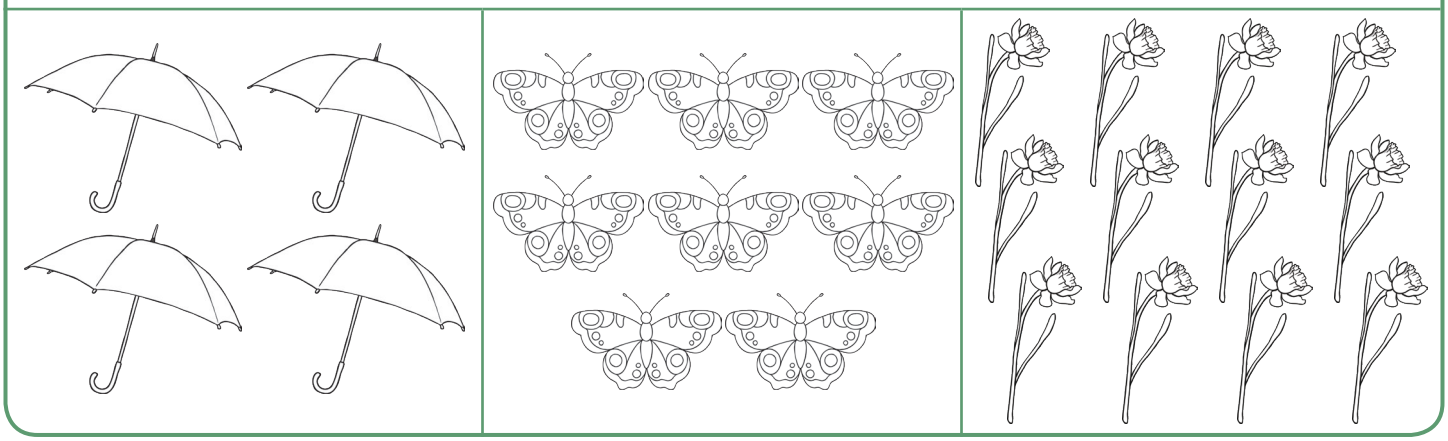

**For each group of spring pictures, colour in $\frac{1}{3}$.**

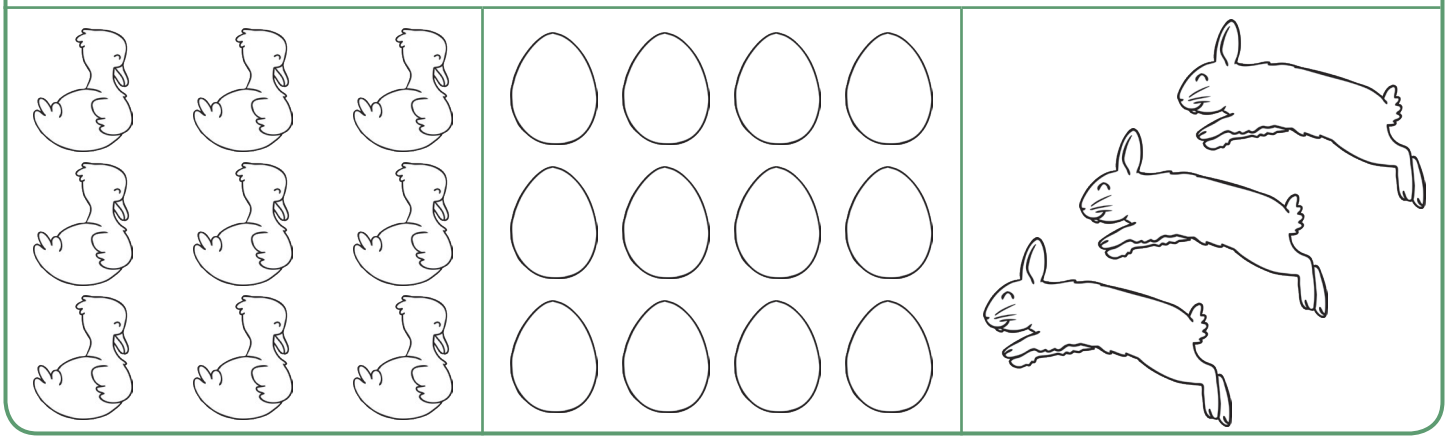



visit twinkl.com

# Measuring Length and Height

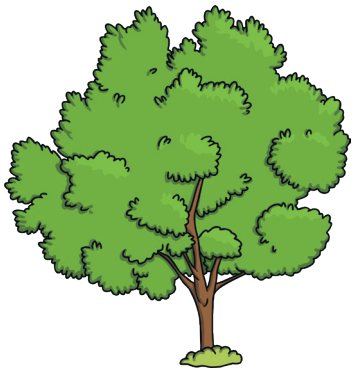

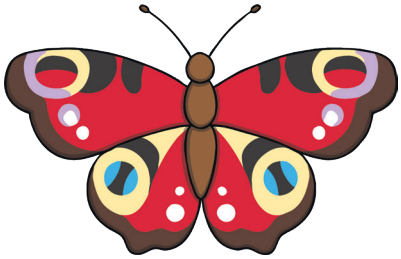

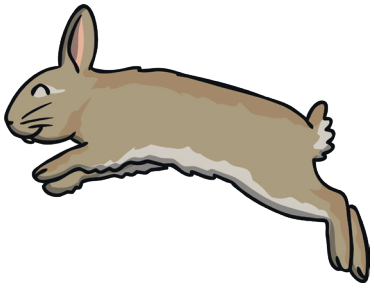

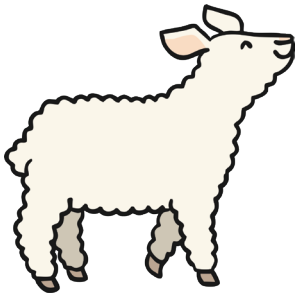

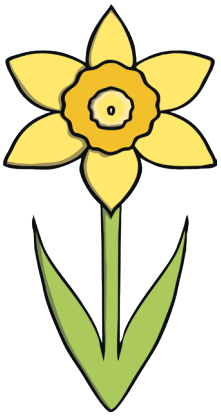

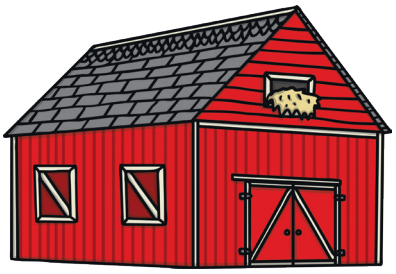

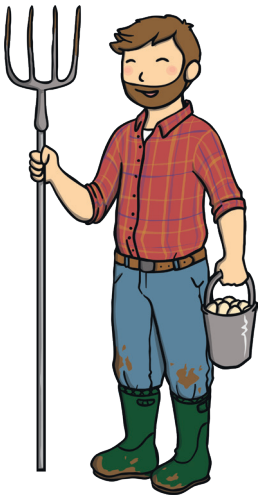

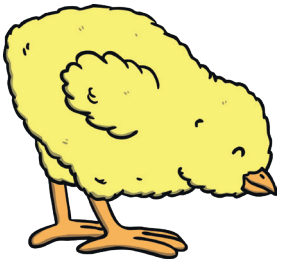

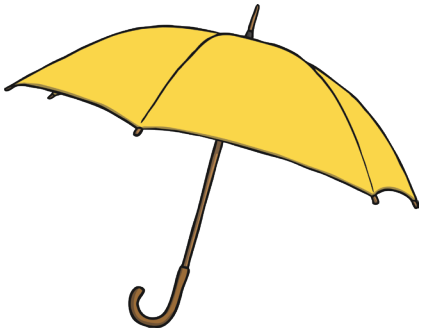

Circle the objects you would measure in centimetres. Tick the objects you would measure in metres.

visit twinkl.com

# Odd and Even Farm Game

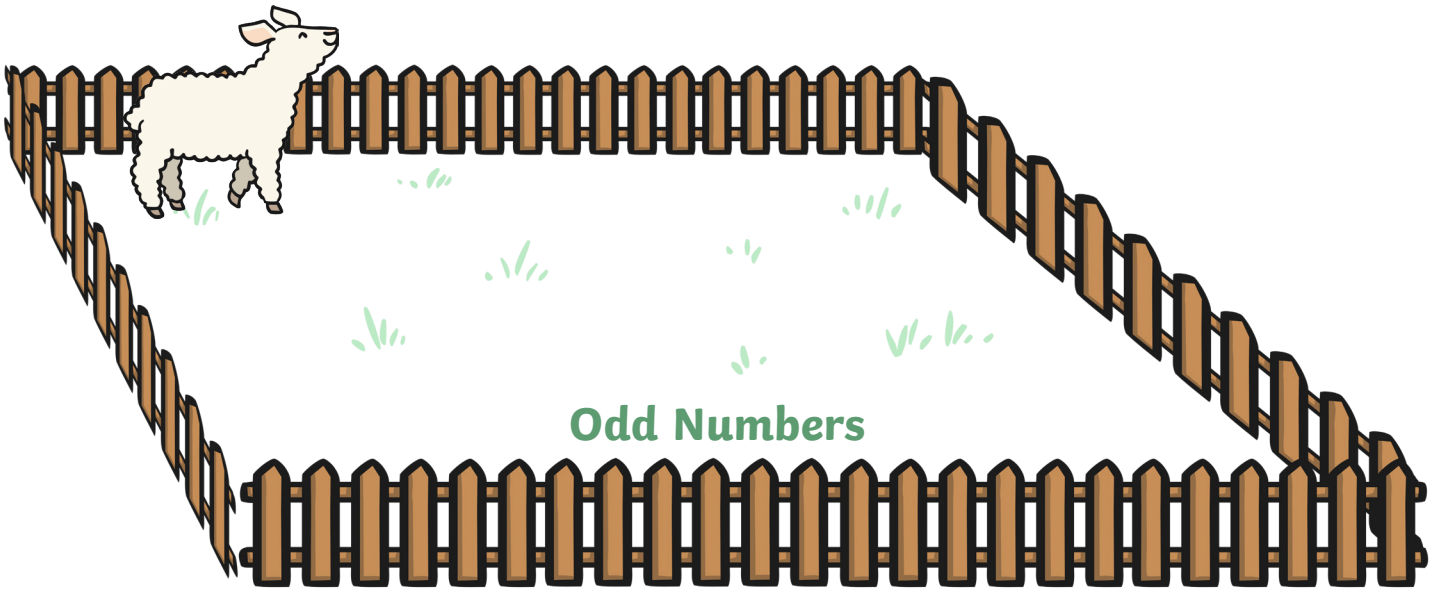

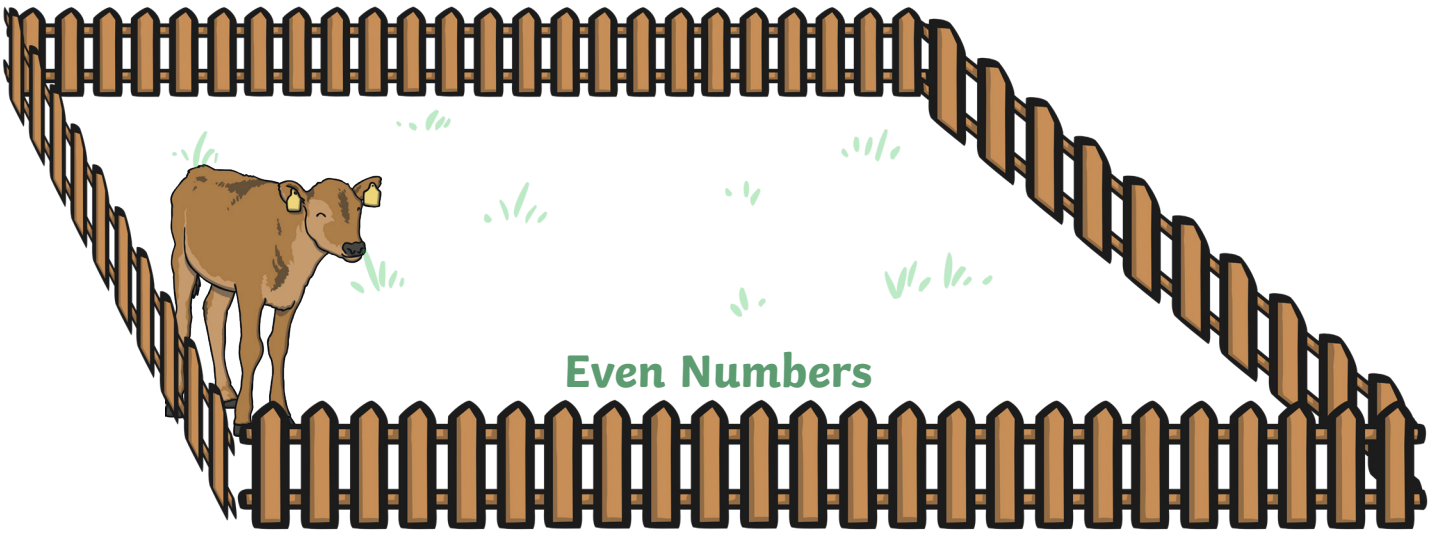

**You will need:**

- Two players
- Two 1-6 dice

**Instructions**

- Decide which player is collecting even numbers and which player is collecting odd numbers.
- When it's your turn, roll both dice and add the numbers together. If the answer is odd, write the number in the lamb's field. If it is even, write it in the calf's field. The first player to collect 10 numbers in their field is the winner.

visit twinkl.com

# Spring Shopping

Work out how much change you would get if you bought these items.

| You buy | You Pay | Change |
|---|---|---|
| £1.00 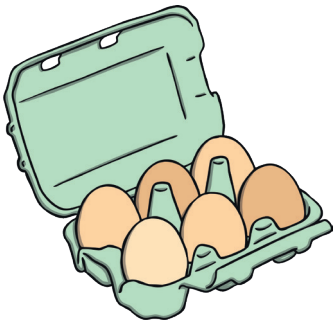 | 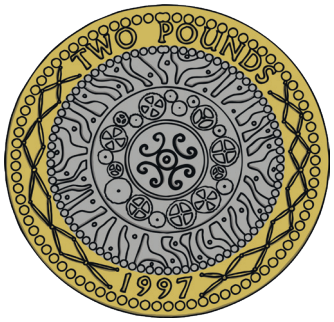  | |
| 80p 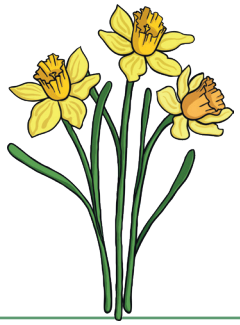 | 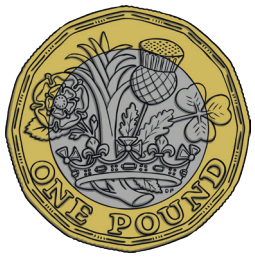  | |
| 20p 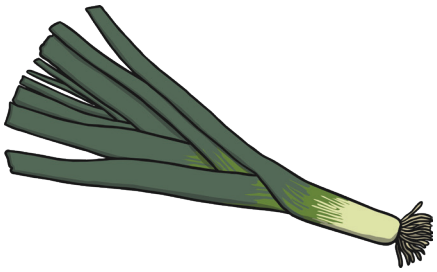 | 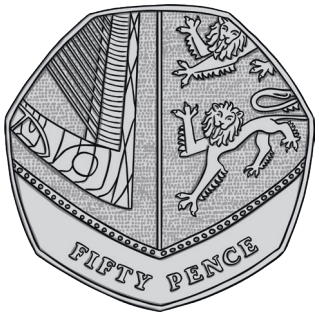  | |
| 60p 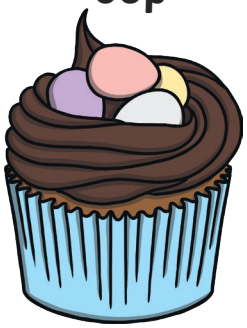 | 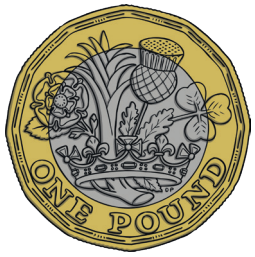  | |

Challenge: Which coins could you get for your change?



visit twinkl.com

# Spring Division by Grouping

Use the spring pictures to complete the sentences and the calculations.

| | | |
|---|---|---|
| 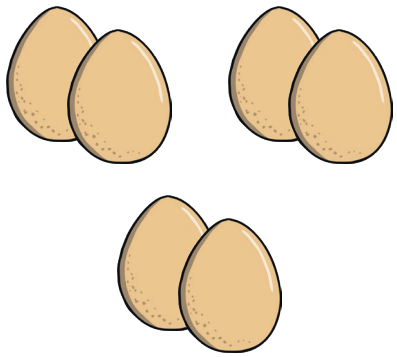 | There are ◯ altogether.<br>There are ◯ groups.<br>There are ◯ in each group. | ◯ ÷ ◯ = ◯<br>◯ × ◯ = ◯ |
| 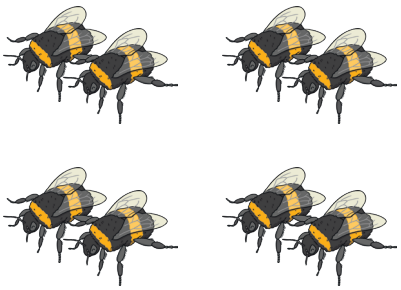 | There are ◯ altogether.<br>There are ◯ groups.<br>There are ◯ in each group. | ◯ ÷ ◯ = ◯<br>◯ × ◯ = ◯ |
| 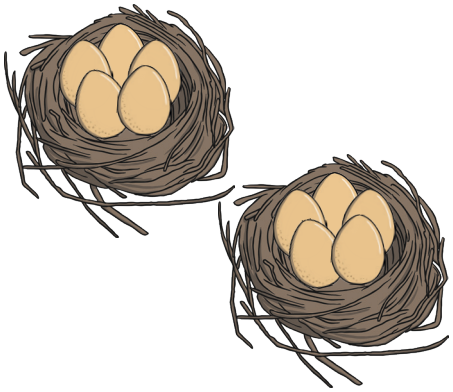 | There are ◯ altogether.<br>There are ◯ groups.<br>There are ◯ in each group. | ◯ ÷ ◯ = ◯<br>◯ × ◯ = ◯ |
| 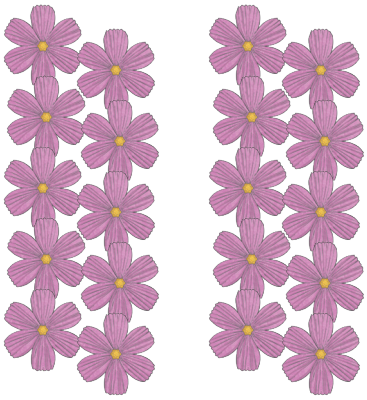 | There are ◯ altogether.<br>There are ◯ groups.<br>There are ◯ in each group. | ◯ ÷ ◯ = ◯<br>◯ × ◯ = ◯ |



visit twinkl.com

# Egg Tens and Ones

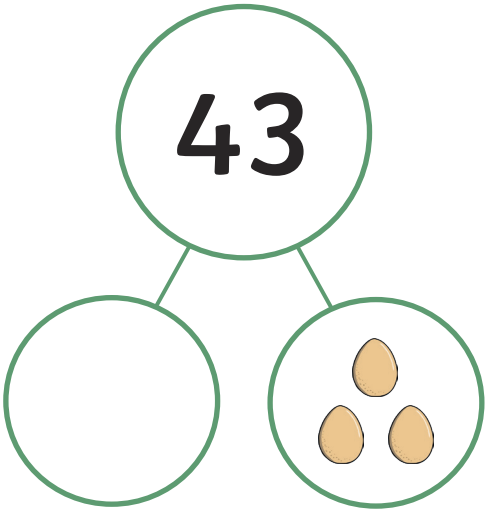

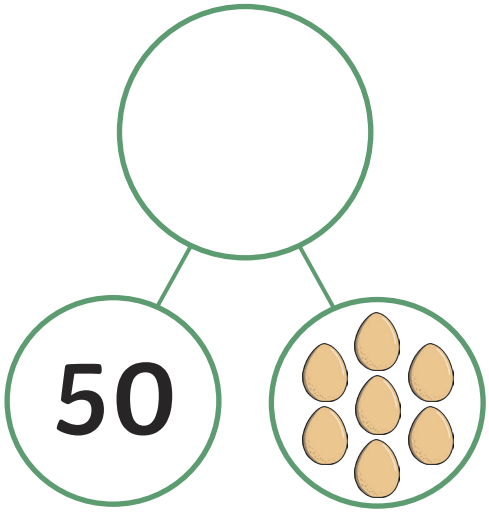

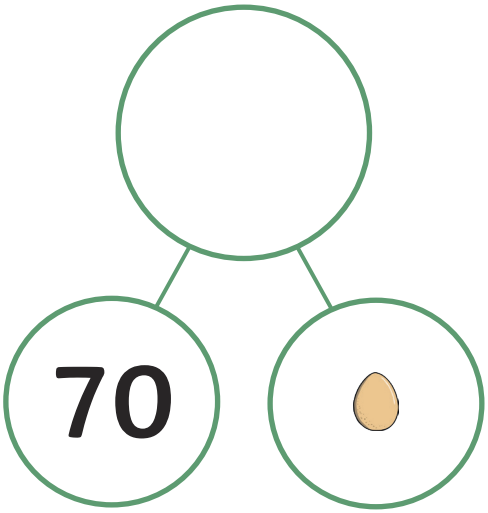

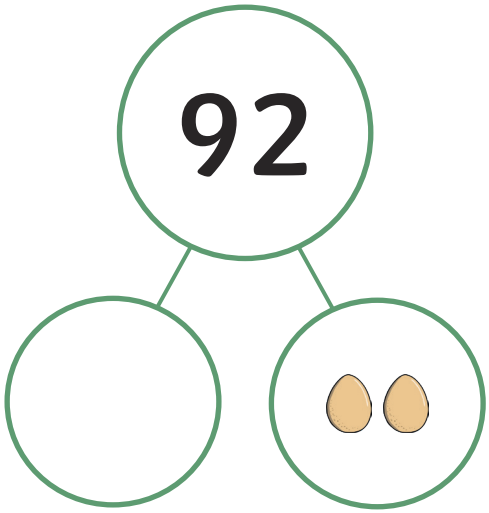

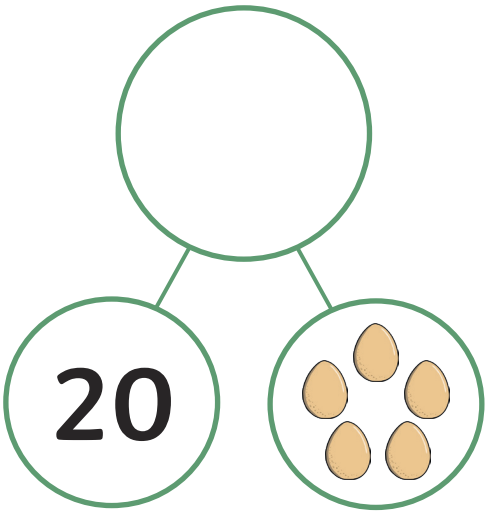

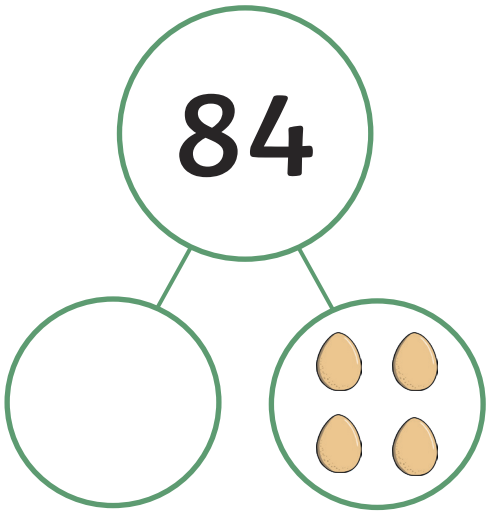

Complete the part-part-whole pictures by adding the missing number.

# Spring Tally Chart

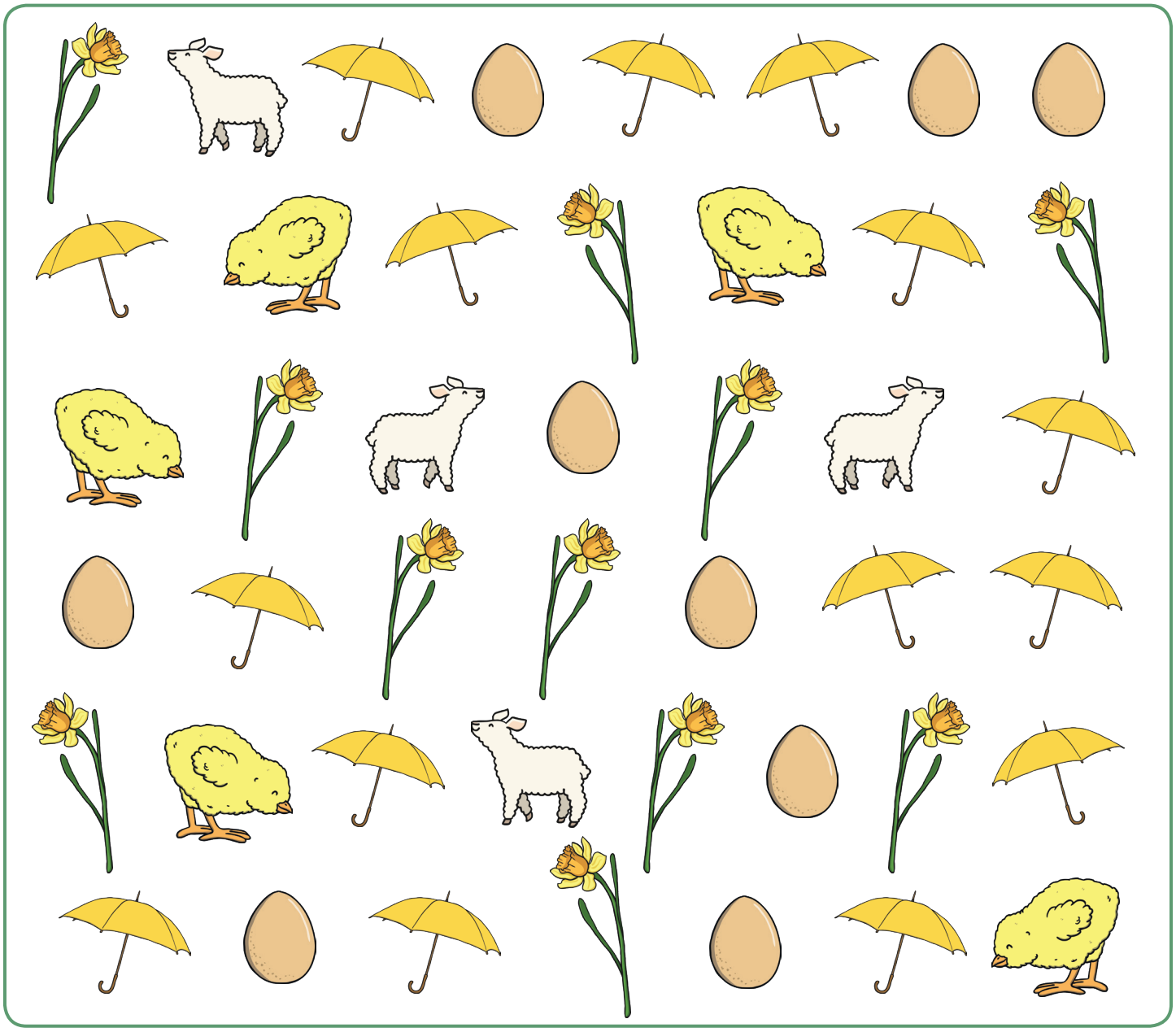

Count the objects to complete the tally chart.

| Spring Picture | Tally | Total |
|---|---|---|
| Chick | | |
| Egg | | |
| Umbrella | | |
| Lamb | | |
| Daffodil | | |



visit twinkl.com

# Chicken and Egg Pictogram

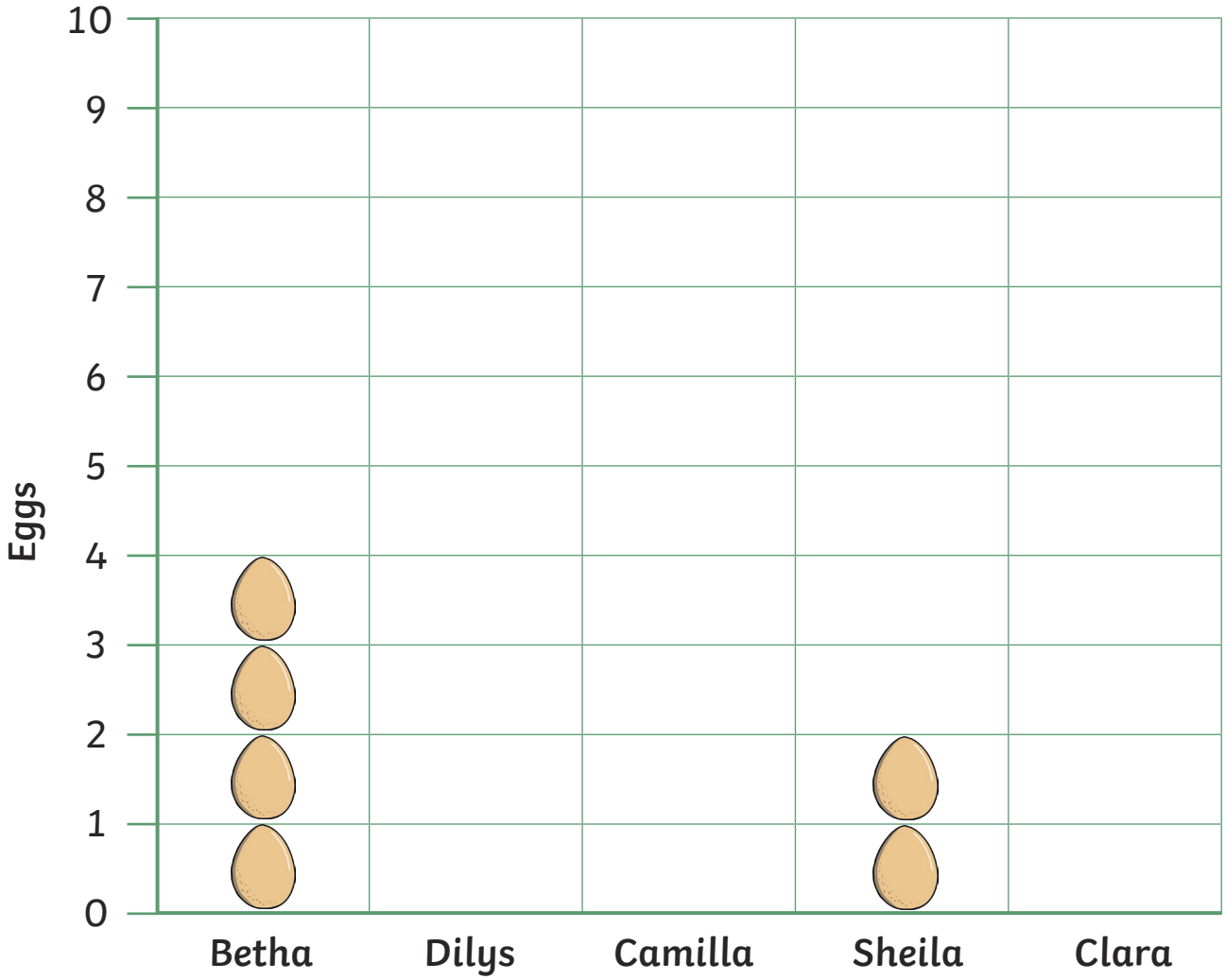

Connie has chickens in her garden. She recorded how many eggs they laid in a week. Complete the tally chart and pictogram using the data given.

| Chicken's name | Tally |
|---|---|
| Bertha | |
| Dilys | 𝍸 I |
| Camilla | 𝍸 II |
| Sheila | |
| Clara | 𝍸 III |

Challenge: How many more eggs did Camilla lay than Bertha?



visit twinkl.com

# Number Representations to 100

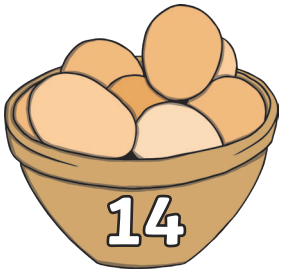

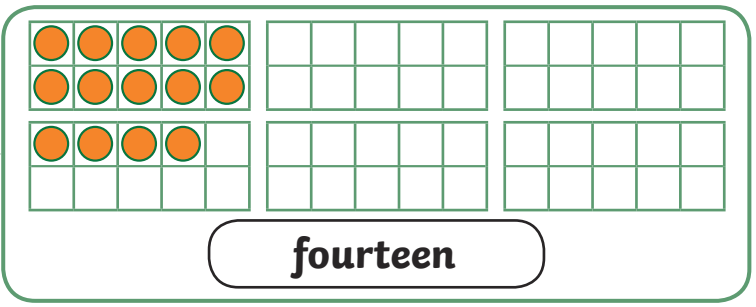

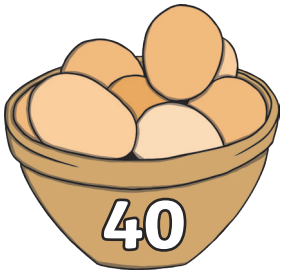

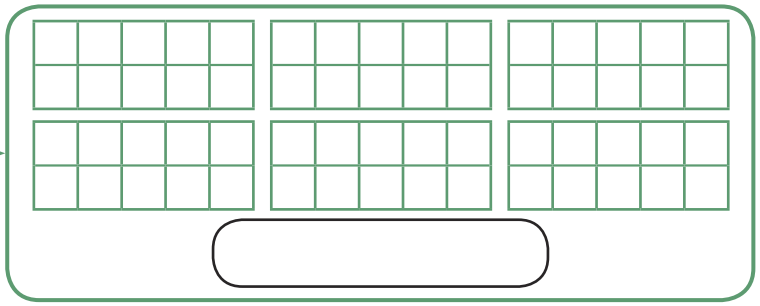

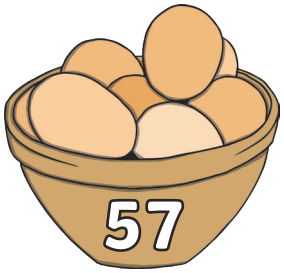

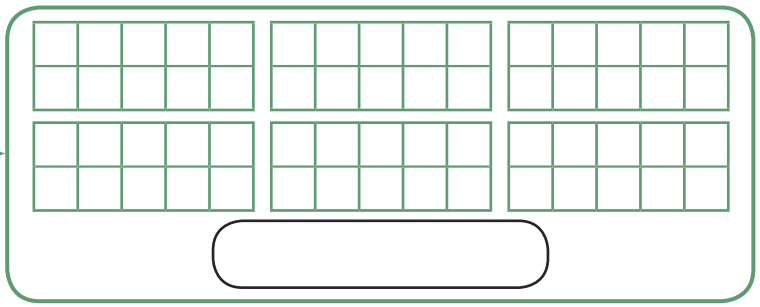

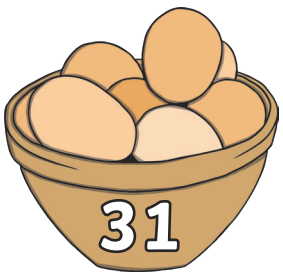

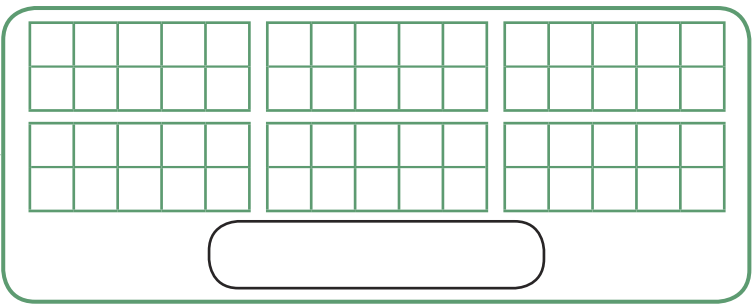

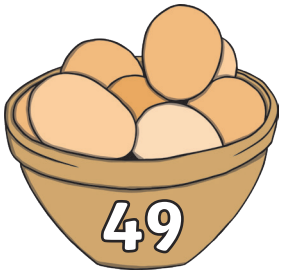

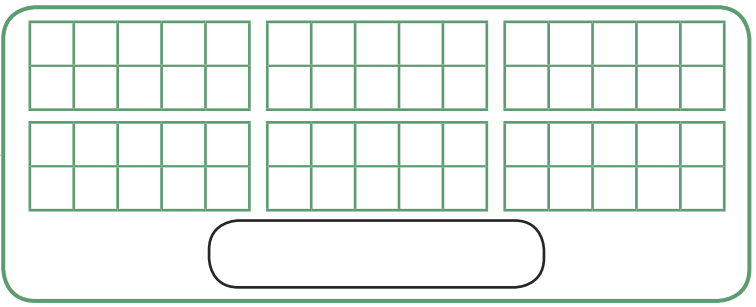

Draw circles in the ten-frames to represent the number on the egg baskets. Write the number in words. The first one has been done for you.

visit twinkl.com